Exercice : Tracer les arcs $\overset{\frown}{A'B'}$ (ou $\overset{\smile}{A'B'}$) de centre O' identiques aux arcs $\overset{\frown}{AB}$ (ou $\overset{\smile}{AB}$) de centre O

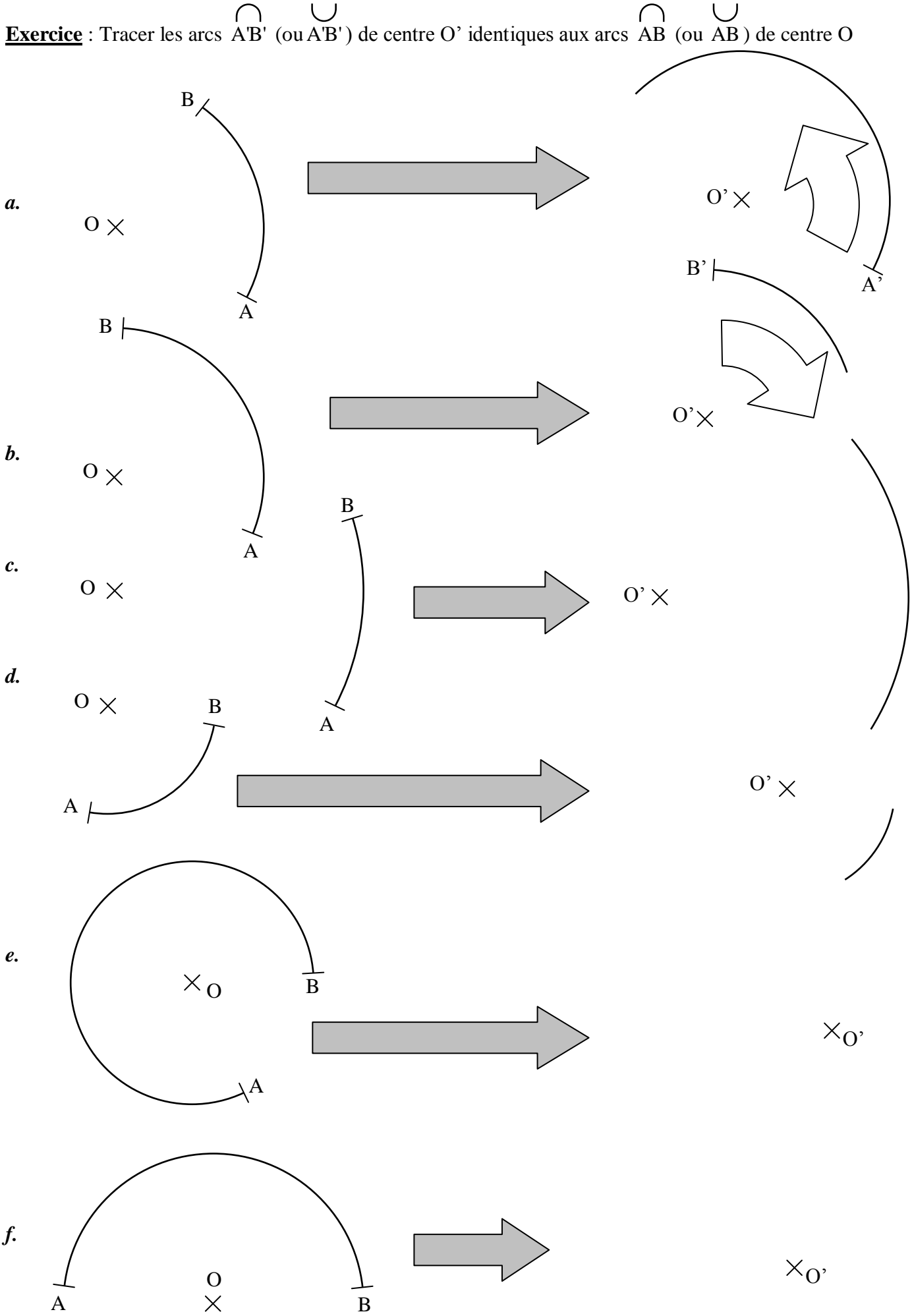